JUMP Math

Fractions Challenge

Level B

jump math™

MULTIPLYING POTENTIAL.

Copyright © 2013 JUMP Math

Excerpts from this publication may be reproduced under licence from Access Copyright, or with the express written permission of JUMP Math, or as permitted by law.

All rights are otherwise reserved, and no part of this publication may be reproduced, stored in a retrieval system, or transmitted in any form or by any means, electronic, mechanical, photocopying, scanning, recording or otherwise, except as specifically authorized.

JUMP Math
One Yonge Street, Suite 1014
Toronto, Ontario M5E 1E5
Canada
www.jumpmath.org

Writer: Dr. John Mighton
Layout: Linh Lam, Gabriella Kerr
Cover Layout: Gabriella Kerr
Cover Photograph: © iStockphoto.com/Andy Dean

ISBN 978-1-927457-20-7

Printed and bound in Canada

F-1A: Counting Shaded Pieces

☐ Count the shaded pieces.

☐ Count all the pieces.

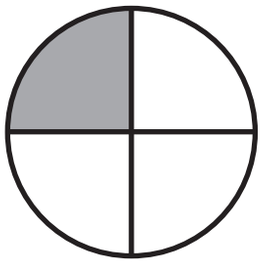

☐ shaded

☐ altogether

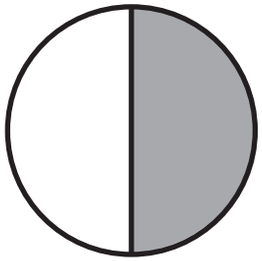

☐ shaded

☐ altogether

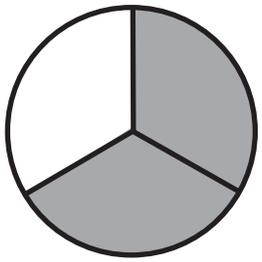

☐ shaded

☐ altogether

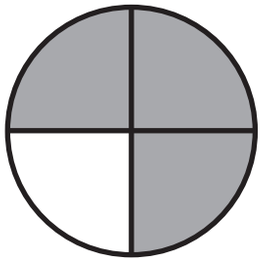

☐ shaded

☐ altogether

COPYRIGHT © 2013 JUMP MATH: NOT TO BE COPIED.

F-1B

☐ Count the shaded squares or pieces.

☐ Count all the squares or pieces.

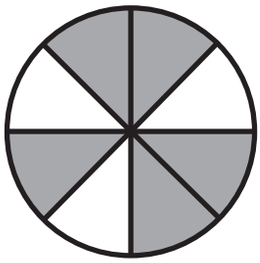

$\frac{5}{\square}$

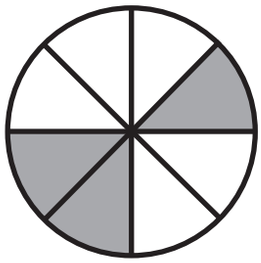

$\frac{\square}{\square}$

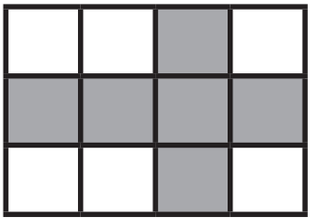

$\frac{\square}{\square}$

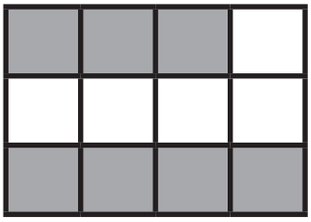

$\frac{\square}{\square}$

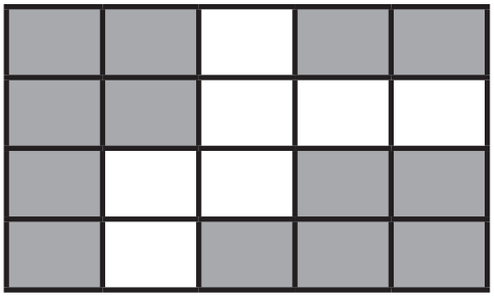

$\frac{\square}{\square}$

COPYRIGHT © 2013 JUMP MATH: NOT TO BE COPIED.

F-2A: Fractions

Write the fraction of shaded squares.

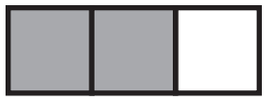

$\frac{2}{3}$

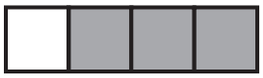

$\frac{\square}{4}$

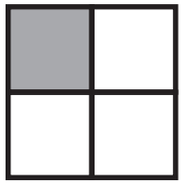

$\frac{1}{\square}$

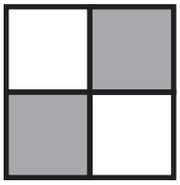

$\frac{\square}{\square}$

Write the fraction of shaded pieces.

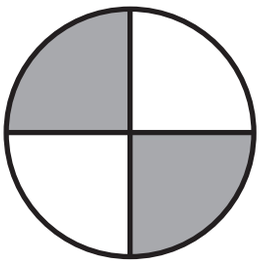

$\frac{\square}{\square}$

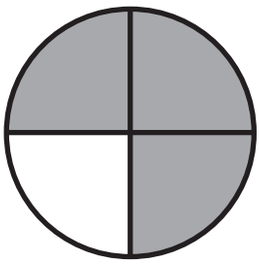

$\frac{\square}{\square}$

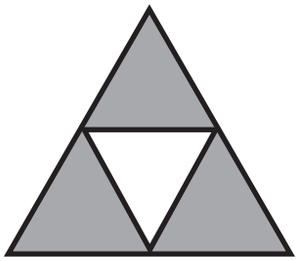

$\frac{\square}{\square}$

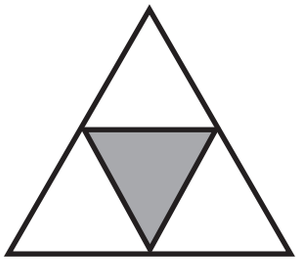

$\frac{\square}{\square}$

COPYRIGHT © 2013 JUMP MATH: NOT TO BE COPIED.

F-2B

Write the fraction of shaded squares.

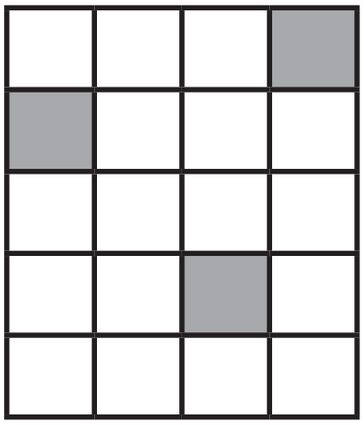

$\frac{\square}{20}$

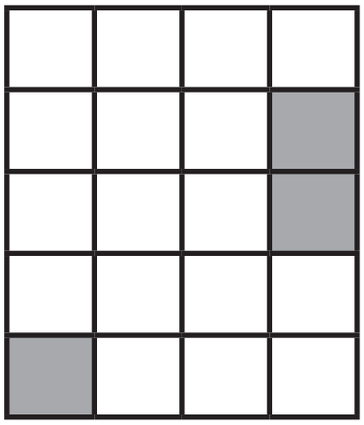

$\frac{\square}{20}$

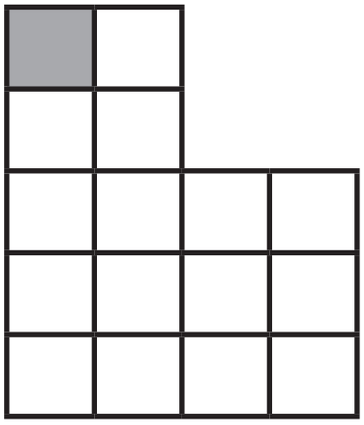

$\frac{\square}{16}$

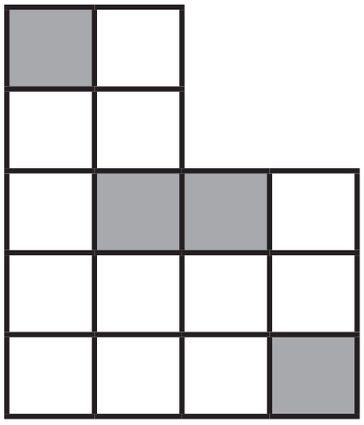

$\frac{\square}{16}$

COPYRIGHT © 2013 JUMP MATH: NOT TO BE COPIED.

F-2C

Write the fraction of shaded pieces.

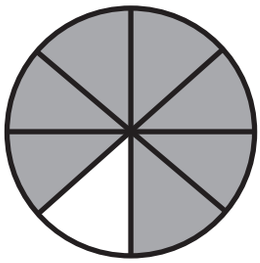

$\frac{\square}{\square}$

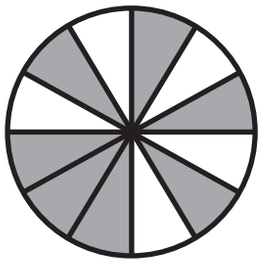

$\frac{\square}{\square}$

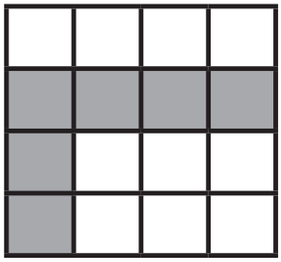

$\frac{\square}{\square}$

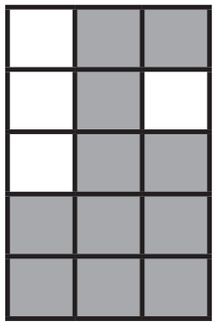

$\frac{\square}{\square}$

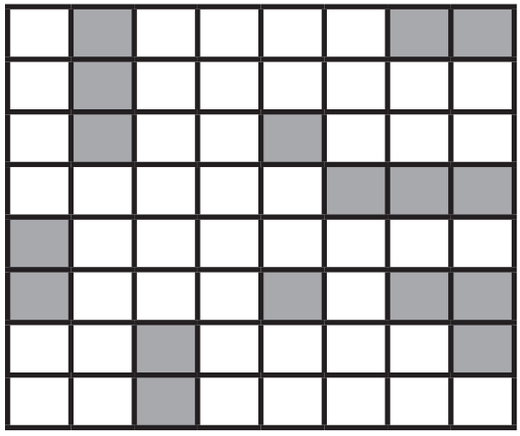

$\frac{\square}{64}$

COPYRIGHT © 2013 JUMP MATH: NOT TO BE COPIED.

F-3A: Adding Fractions

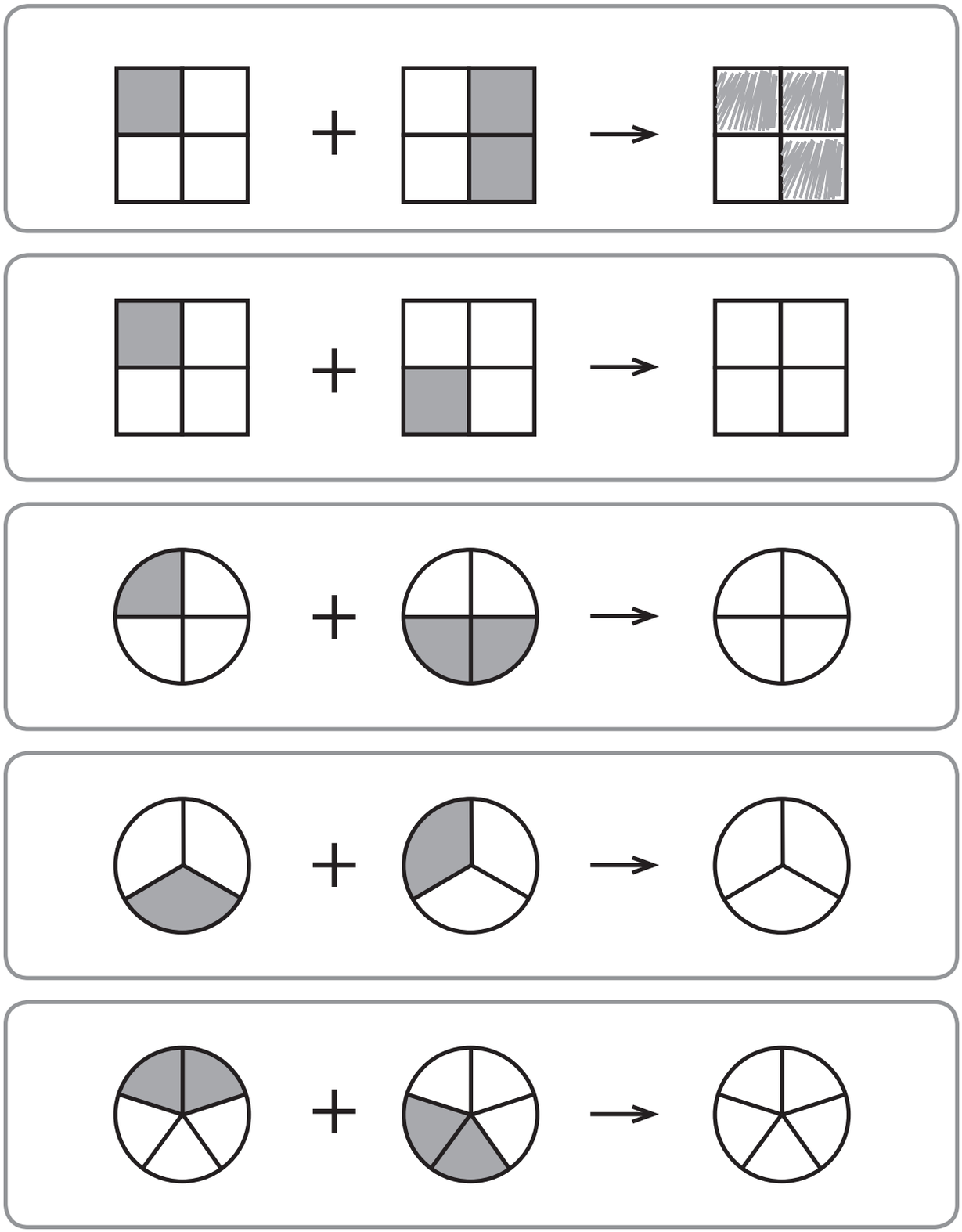

Move the pieces.

COPYRIGHT © 2013 JUMP MATH: NOT TO BE COPIED.

F-3B

Add the fractions!

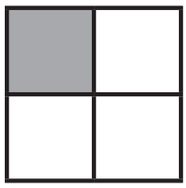

$\frac{1}{4}$ + $\frac{2}{4}$ = $\frac{\square}{4}$ shaded / all

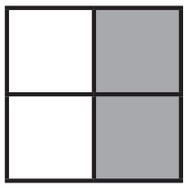

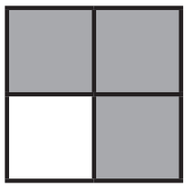

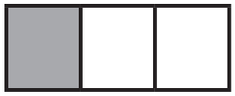

$\frac{1}{3}$ + $\frac{1}{3}$ = $\frac{\square}{3}$ shaded / all

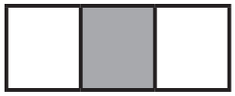

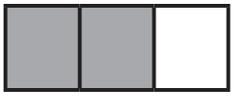

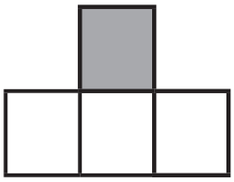

$\frac{1}{4}$ + $\frac{2}{4}$ = $\frac{\square}{\square}$ shaded / all

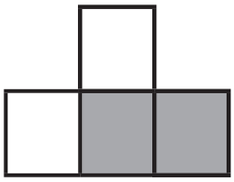

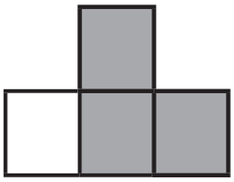

COPYRIGHT © 2013 JUMP MATH: NOT TO BE COPIED.

F-3C

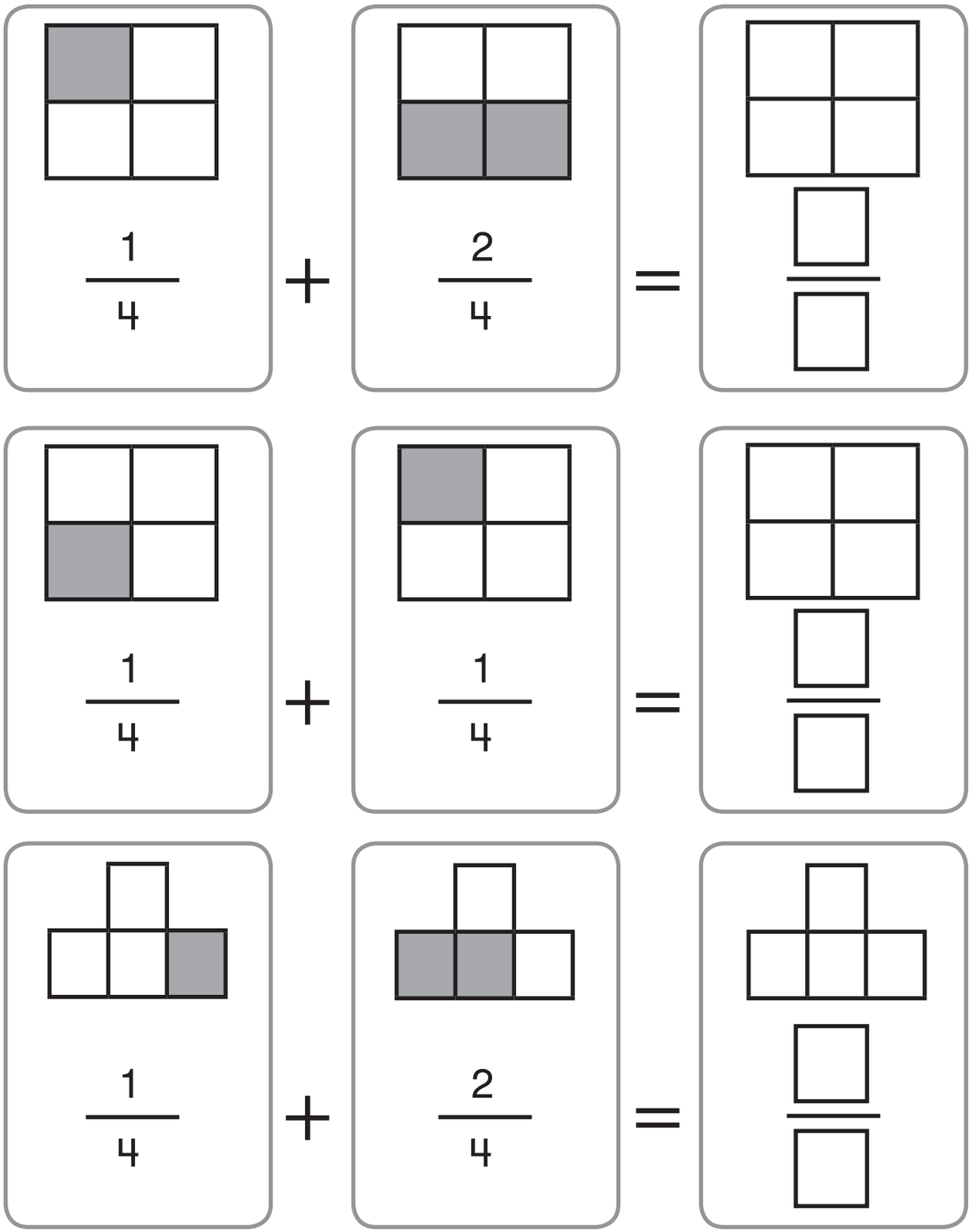

Shade the same squares in the last box.

COPYRIGHT © 2013 JUMP MATH: NOT TO BE COPIED.

F-4A: Adding Fractions (Advanced)

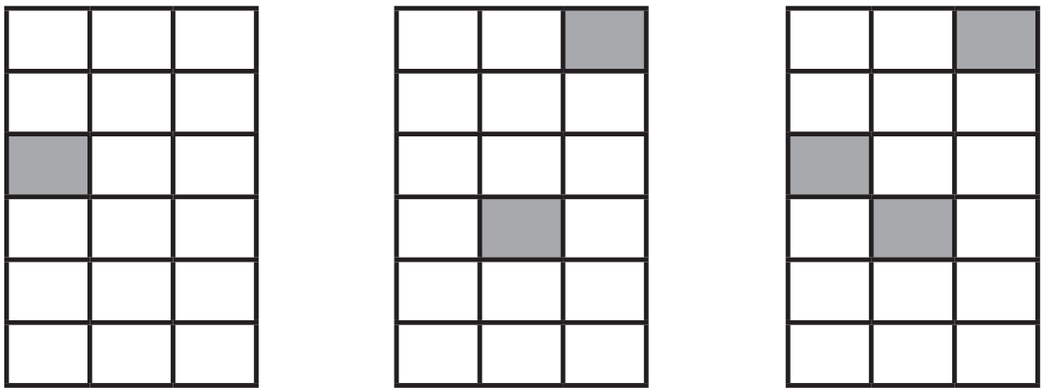

Add the fractions.

$$\frac{1}{18} + \frac{2}{18} = \frac{\square}{18}$$

☐ Now shade the same squares in the last box.

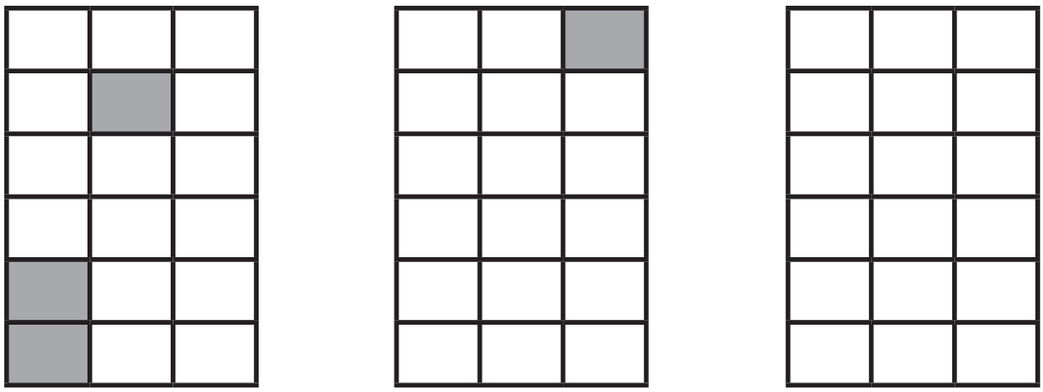

☐ Add the fractions.

$$\frac{3}{18} + \frac{1}{18} = \frac{\square}{18}$$

COPYRIGHT © 2013 JUMP MATH: NOT TO BE COPIED.

F-4B

Shade the same squares in the last box.
Add the fractions.

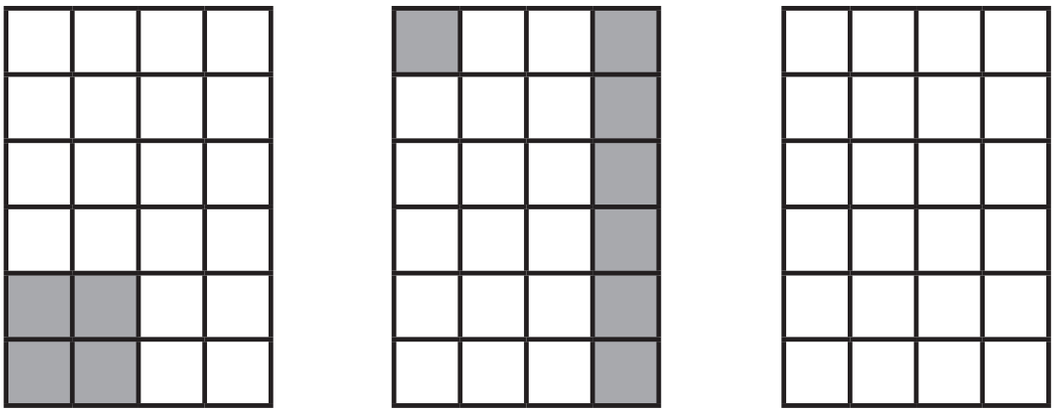

$$\frac{4}{24} + \frac{7}{24} = \frac{\square}{24}$$

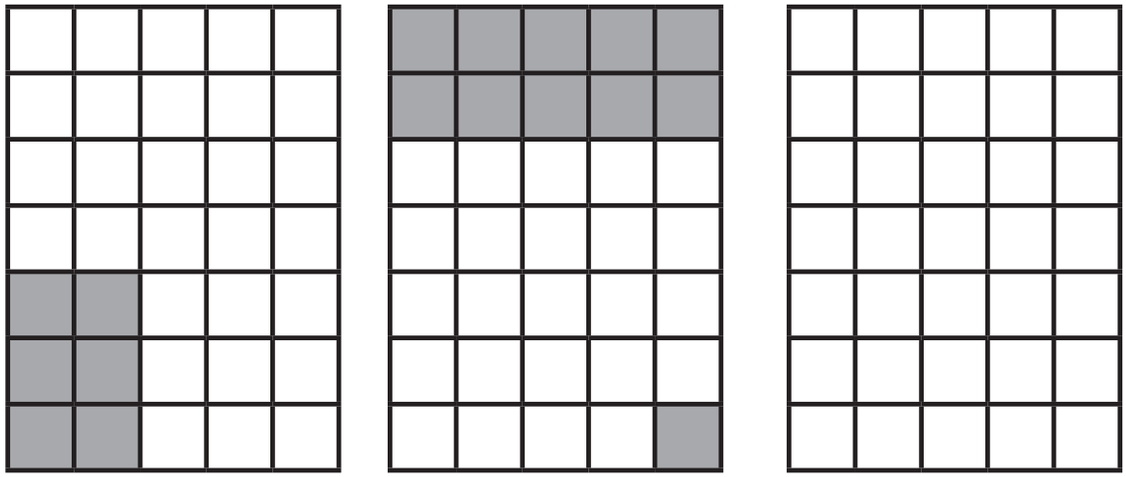

$$\frac{6}{35} + \frac{11}{35} = \frac{\square}{35}$$

COPYRIGHT © 2013 JUMP MATH: NOT TO BE COPIED.

F-5A: Adding Fractions without Pictures

Add the fractions.

$$\frac{1}{35} + \frac{3}{35} = \frac{\square}{35}$$

$$\frac{2}{17} + \frac{1}{17} = \frac{\square}{17}$$

$$\frac{2}{27} + \frac{2}{27} = \frac{\square}{27}$$

$$\frac{3}{19} + \frac{1}{19} = \frac{\square}{19}$$

$$\frac{1}{63} + \frac{1}{63} = \frac{\square}{63}$$

$$\frac{1}{5} + \frac{2}{5} = \frac{\square}{5}$$

BONUS:

$$\frac{2}{187} + \frac{1}{187} = \frac{\square}{187}$$

COPYRIGHT © 2013 JUMP MATH: NOT TO BE COPIED.

F-5B

Add the fractions.

$$\frac{7}{21} + \frac{5}{21} = \frac{\square}{21}$$

$$\frac{8}{41} + \frac{7}{41} = \frac{\square}{41}$$

$$\frac{16}{85} + \frac{3}{85} = \frac{\square}{85}$$

$$\frac{2}{49} + \frac{13}{49} = \frac{\square}{49}$$

$$\frac{89}{95} + \frac{2}{95} = \frac{\square}{95}$$

$$\frac{13}{50} + \frac{3}{50} = \frac{\square}{50}$$

$$\frac{58}{67} + \frac{3}{67} = \frac{\square}{67}$$

$$\frac{4}{231} + \frac{92}{231} = \frac{\square}{231}$$

BONUS:

$$\frac{3}{17} + \frac{12}{17} = \frac{\square}{\square}$$

$$\frac{13}{87} + \frac{3}{87} = \frac{\square}{\square}$$

COPYRIGHT © 2013 JUMP MATH: NOT TO BE COPIED.

F-5C: Advanced

$$\frac{2}{7} + \frac{1}{7} + \frac{1}{7} = \frac{\square}{7}$$

$$\frac{3}{11} + \frac{3}{11} + \frac{2}{11} = \frac{\square}{11}$$

$$\frac{5}{22} + \frac{5}{22} + \frac{2}{22} + \frac{1}{22} = \frac{\square}{\square}$$

BONUS:

$$\frac{2}{31} + \frac{2}{31} + \frac{2}{31} + \frac{4}{31} + \frac{1}{31} = \frac{\square}{\square}$$

SUPER BONUS:

Fill in the missing numbers.

$$\frac{\square}{12} + \frac{4}{12} = \frac{7}{12}$$

$$\frac{\square}{\square} + \frac{8}{\square} = \frac{10}{57}$$

COPYRIGHT © 2013 JUMP MATH: NOT TO BE COPIED.